Training Mission – Shooting Star

Directions: Mathbot invited you to the fair. You are going to play the Shooting Star game. Select 4 to 7 stars which, when added together, will hit the target number. Each star can only be used once. List the numbers that you use.

Game 1

Target Number = 8
List Numbers Selected

_____

2	3	2	1
4	0	1	6
7	15	3	1

Game 2

Target Number = 13
List Numbers Selected

_____

6	15	2	4
20	-2	-1	3
-5	4	5	9

Game 3

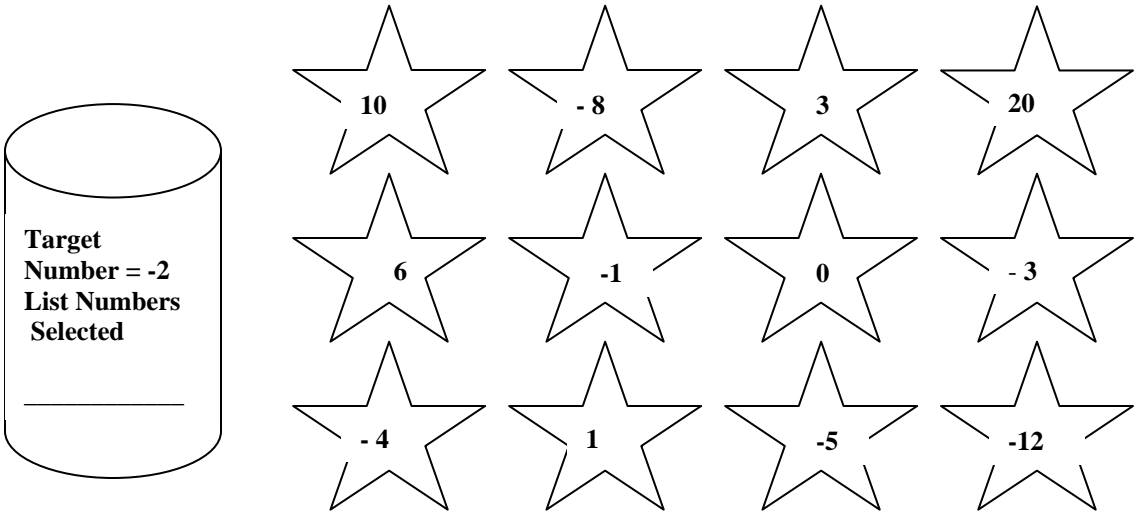

Summing it Up: Describe the strategy you used to play shooting star. Did your strategy change when negative numbers were introduced in game 2 and 3?

_____

_____

_____

_____

_____

_____

_____

_____